LESSON 8.3

NAME _____ DATE _____

Practice B

For use with pages 424–429

Find the area of the quadrilateral.

1.

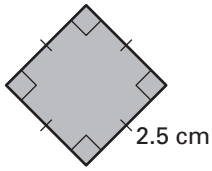

2.

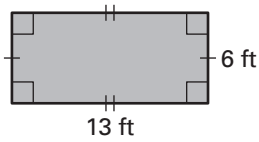

3.

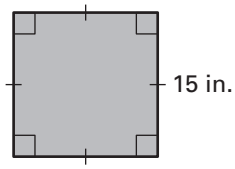

4.

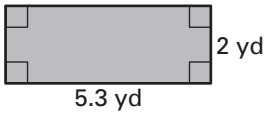

5.

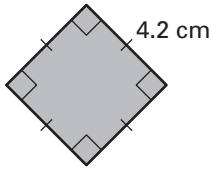

6.

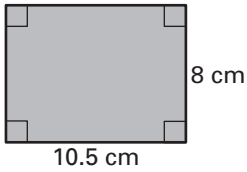

Sketch the figure and find its area.

7. a square with side lengths of 3.5 yards

8. a rectangle with a base of 7.2 meters and a height of 4 meters

In Exercises 9–11, *A* gives the area of the rectangle. Find the missing side length.

9.

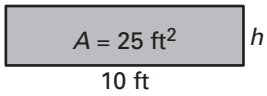

10.

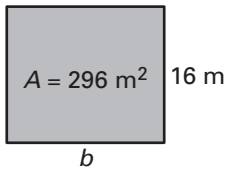

11.

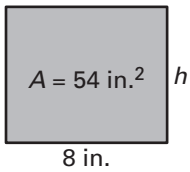

In Exercises 12–14, find the area of the polygon made up of rectangles.

12.

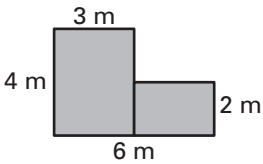

13.

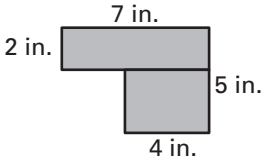

14.

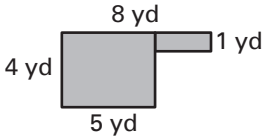

15.

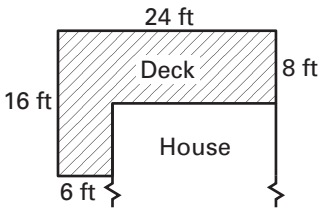

A deck wraps around the back of a house. Find the area of the deck made up of rectangles.

Lesson 8.3

Copyright © McDougal Littell Inc.
All rights reserved.